Rechnen mit Marienkäfern

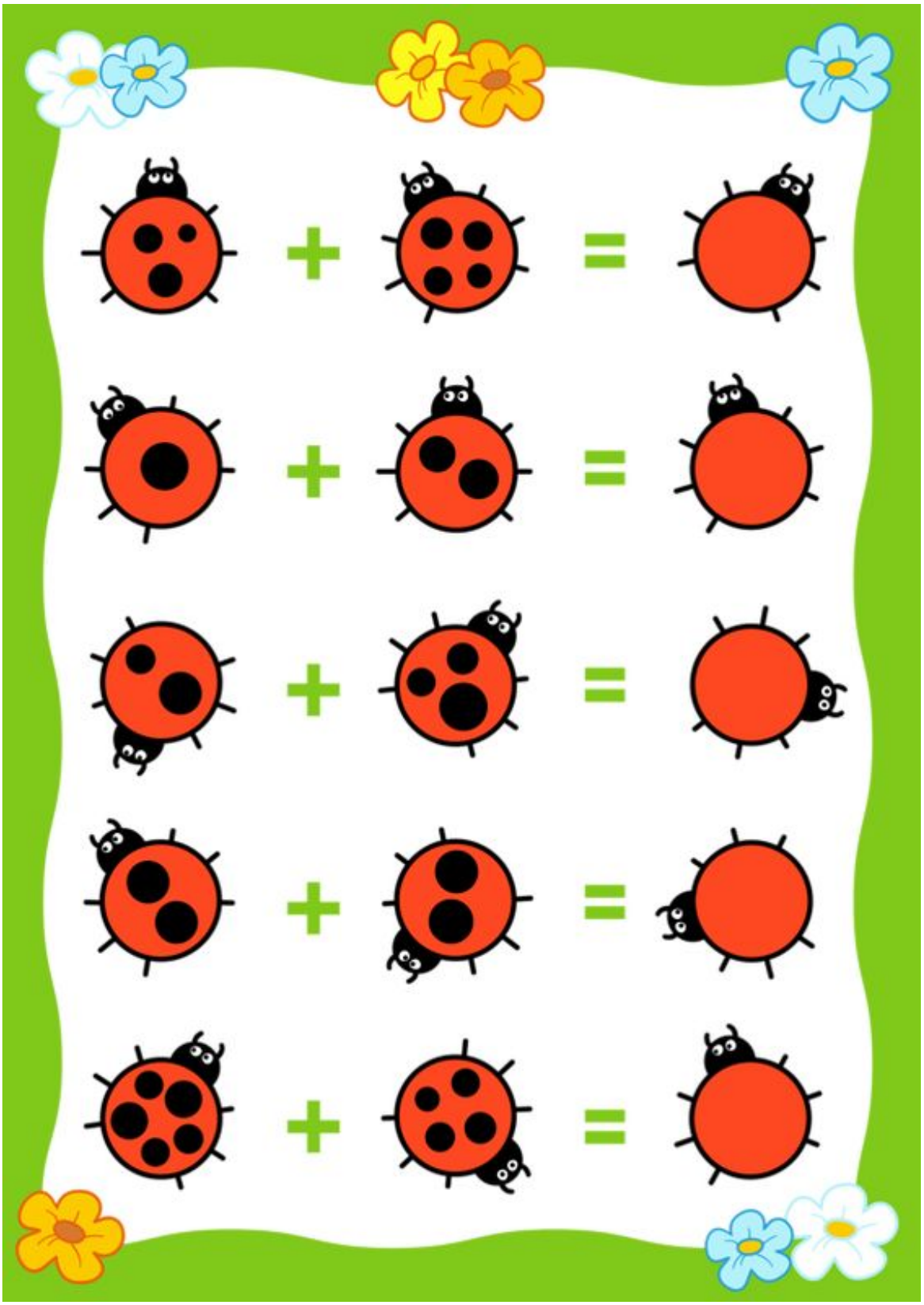

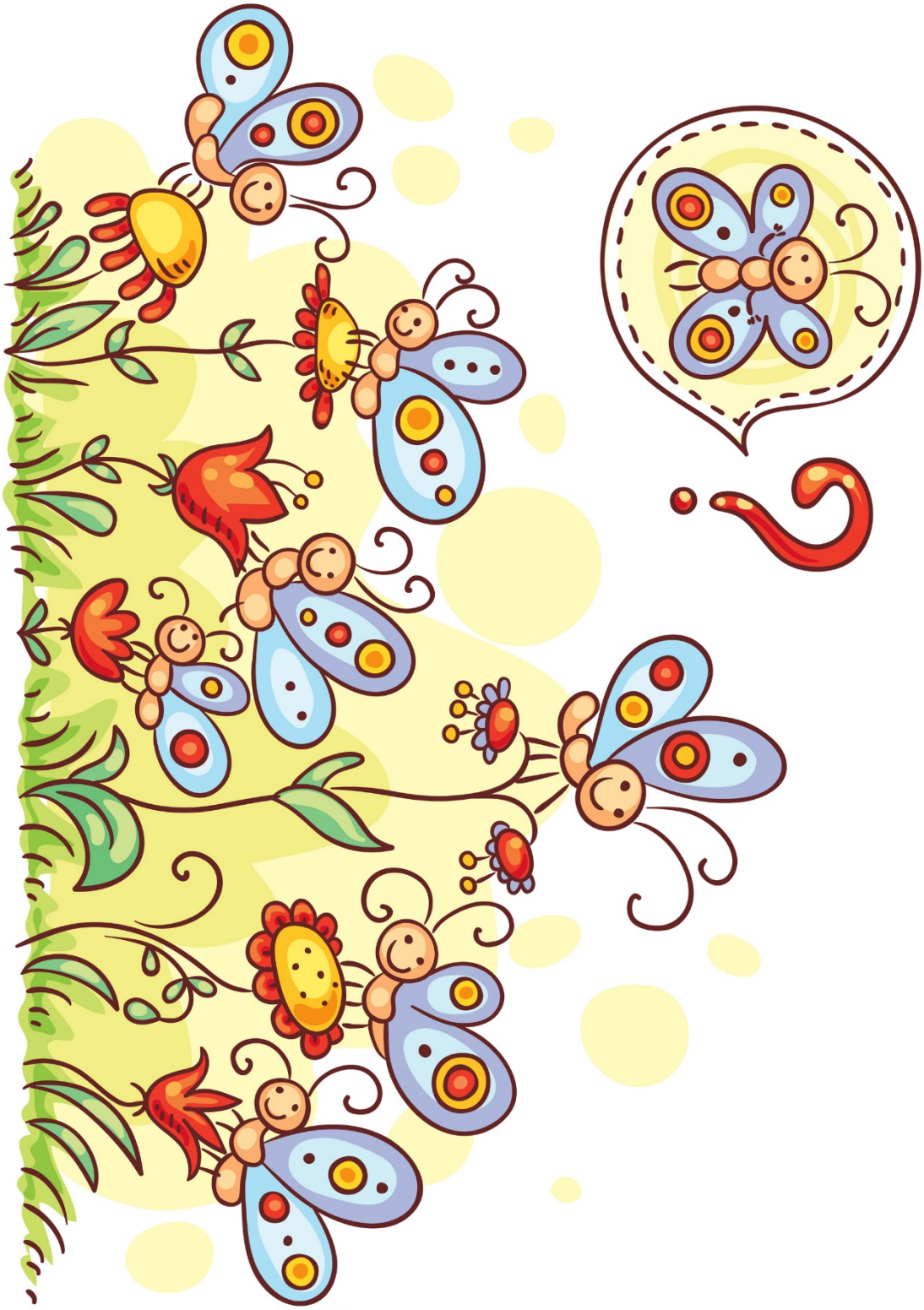

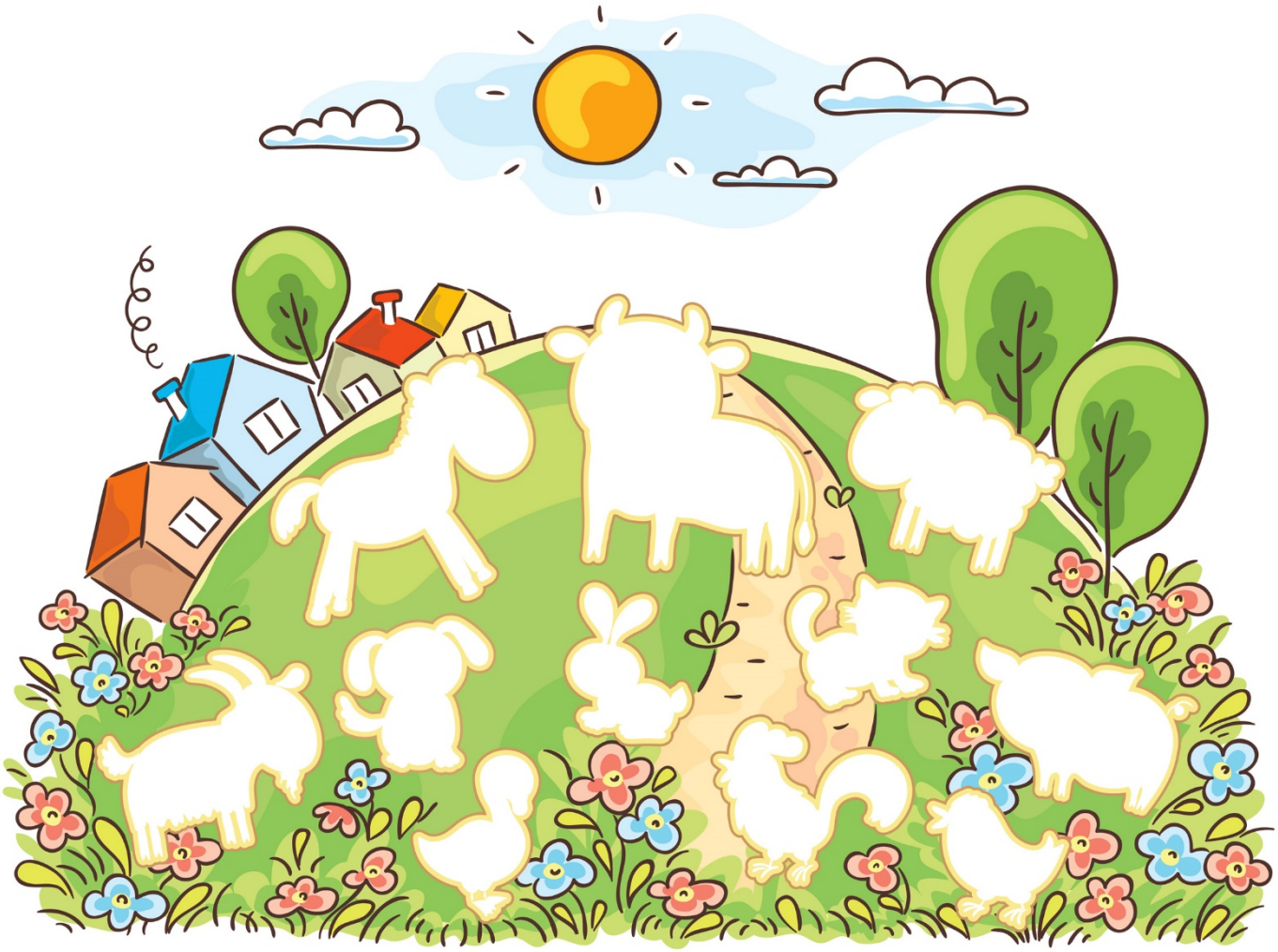

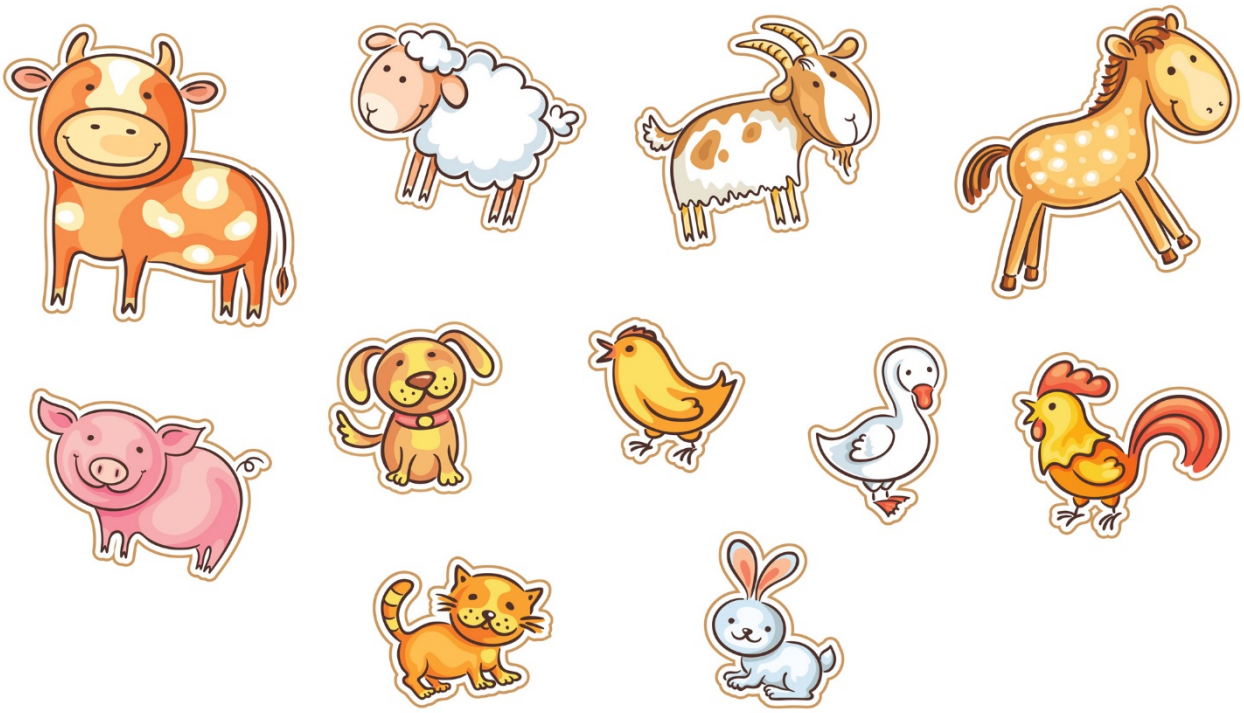

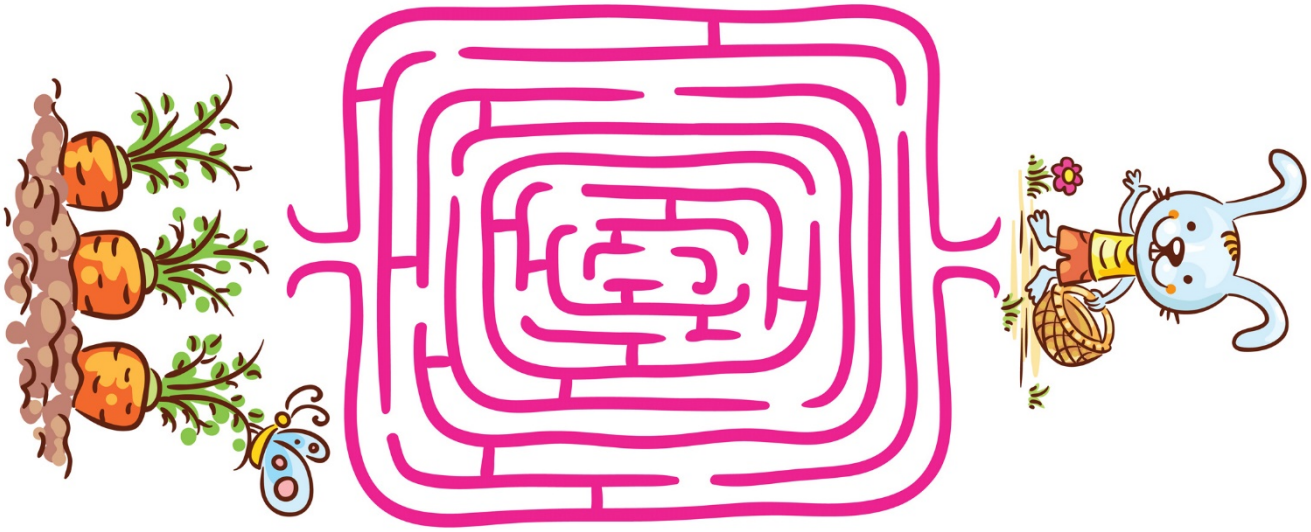

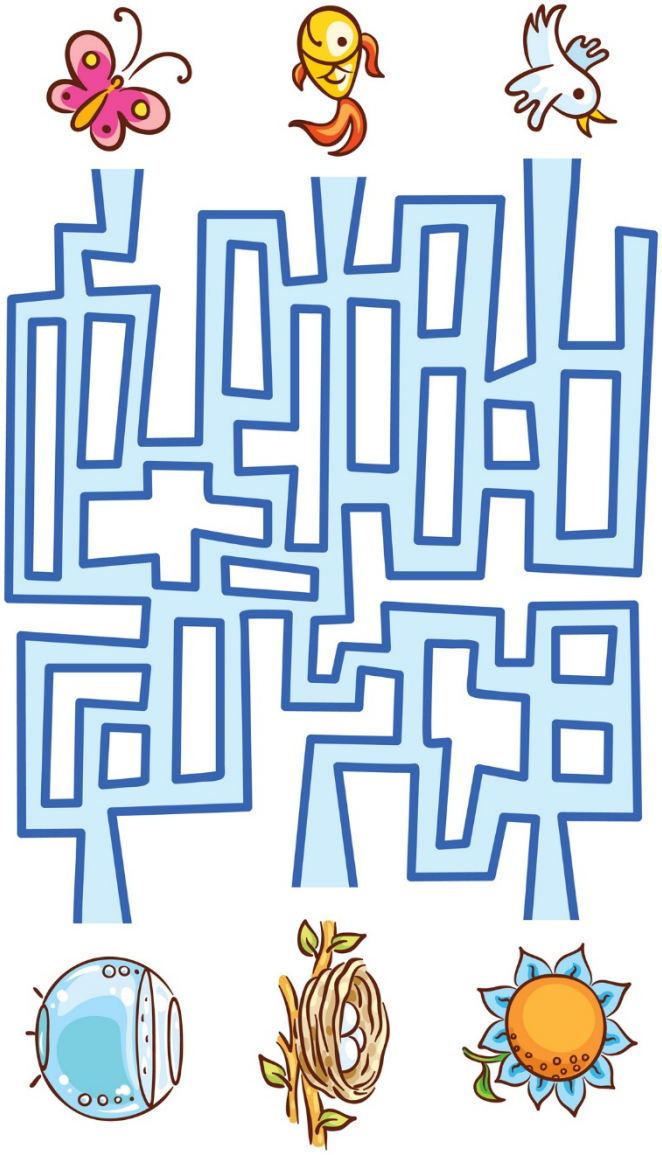

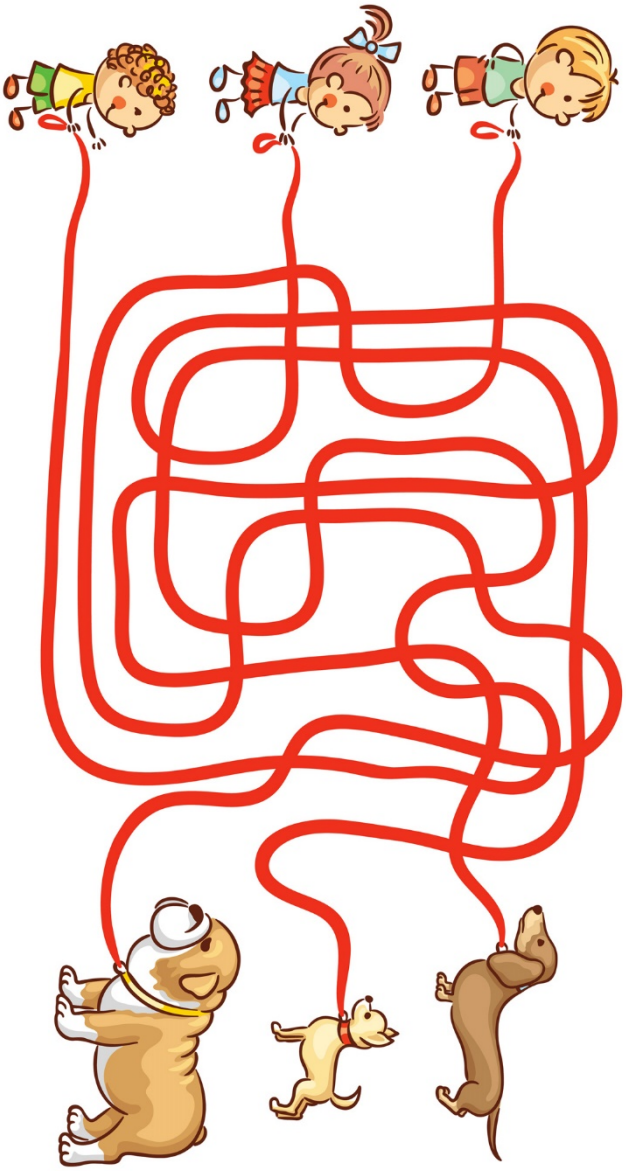

Zähle die Punkte der Marienkäfer zusammen und Zeichne sie am Ende auf

Was passt nicht?

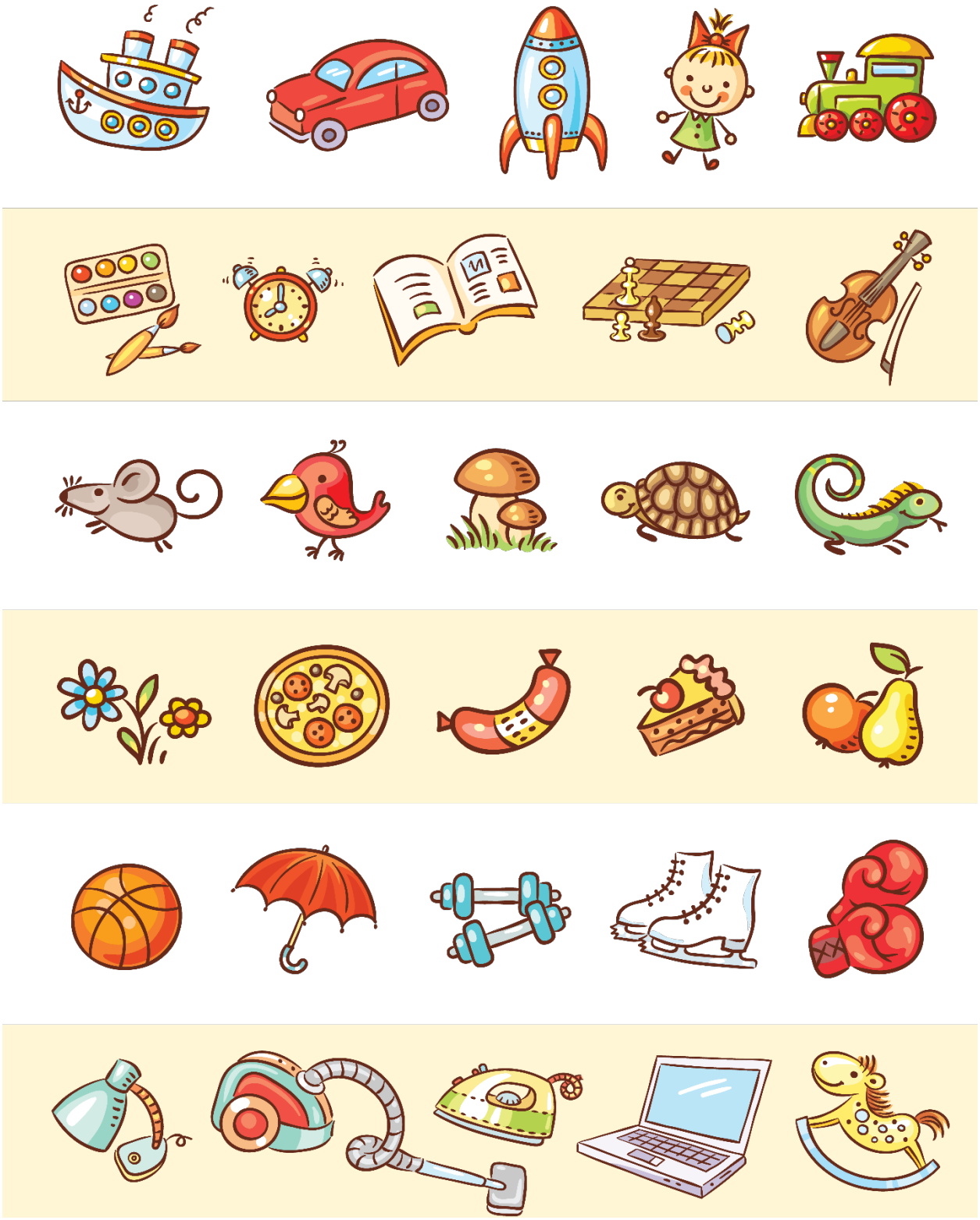

Welches Tier isst was?

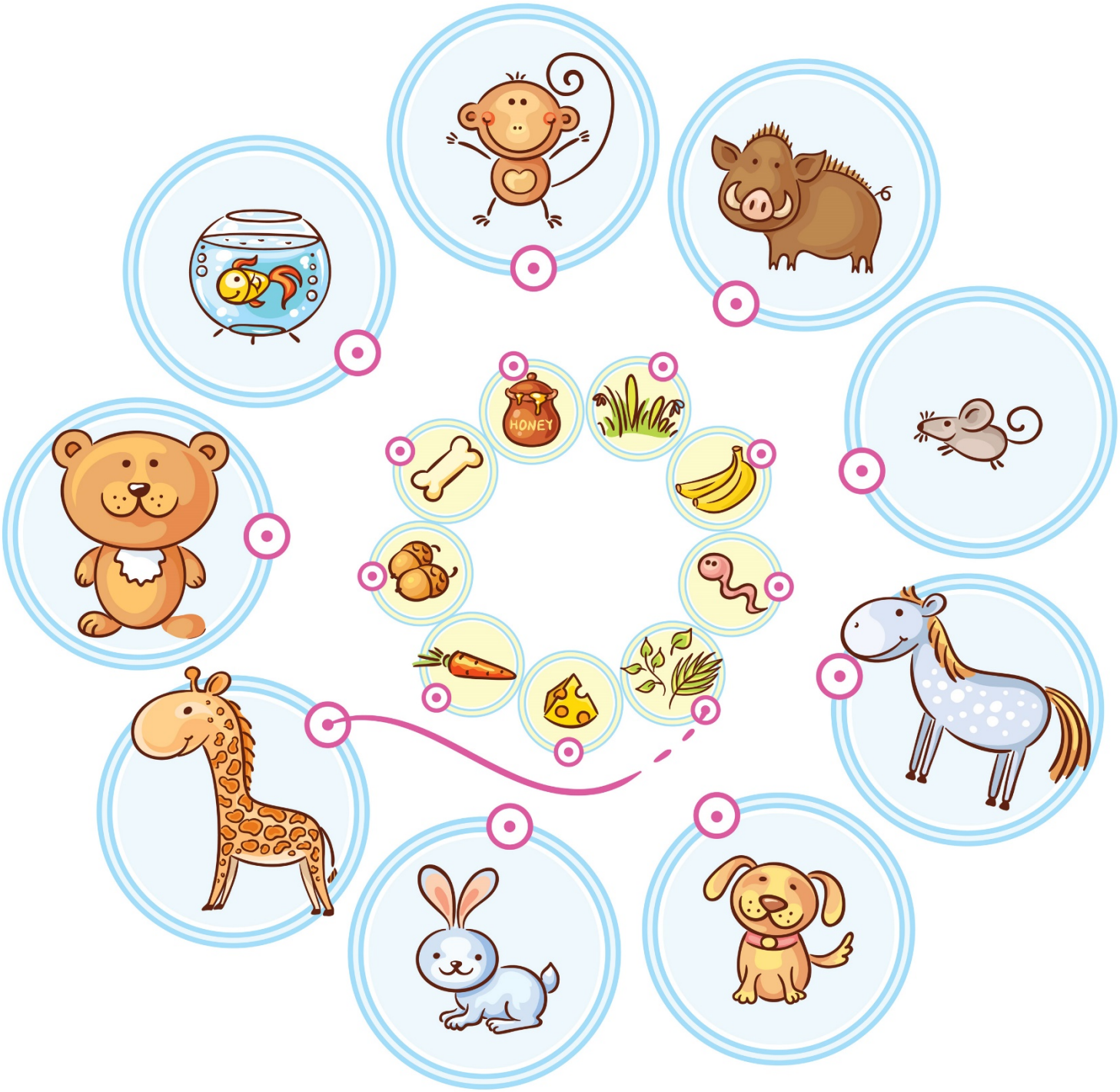